Nom _____ Date _____

Multiplication: Additions répétées

Pour chaque modèle, écris l'addition répétée qui convient.

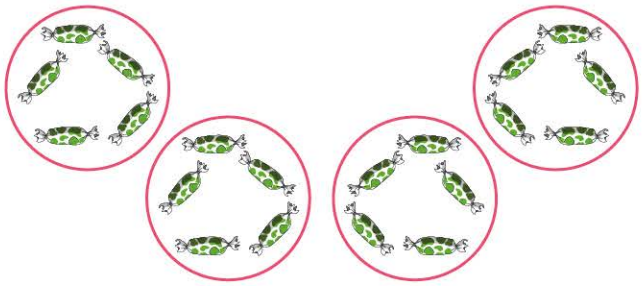

5 + 5 + 5 + 5 =

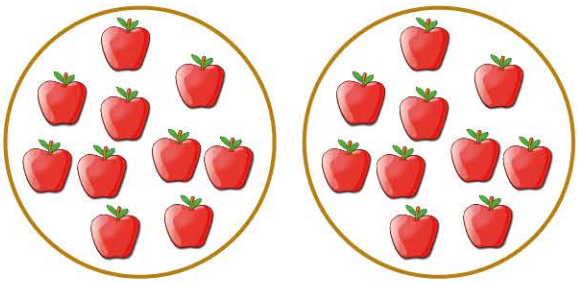

___ + ___ =

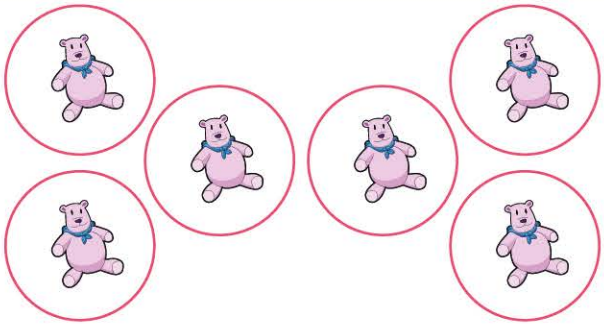

___ + ___ + ___ + ___ + ___ + ___ =

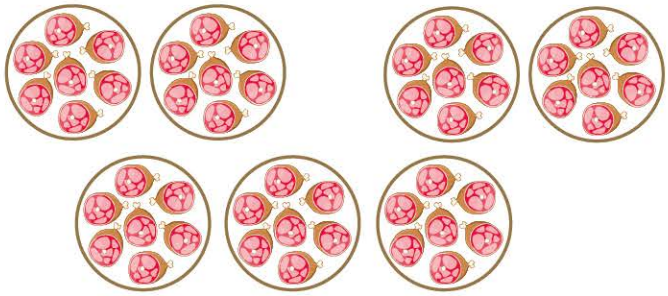

___ + ___ + ___ + ___ + ___ + ___ + ___ =

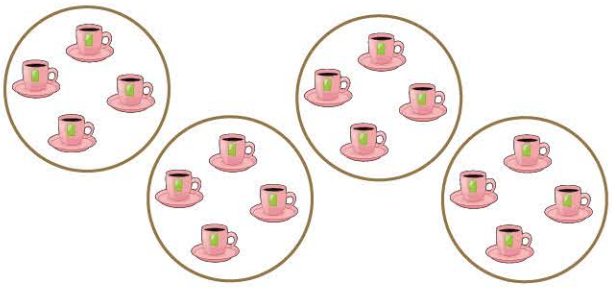

___ + ___ + ___ + ___ =

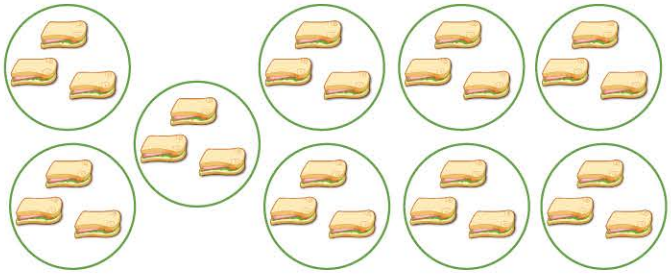

___ + ___ + ___ + ___ + ___ + ___ + ___ + ___ + ___ =

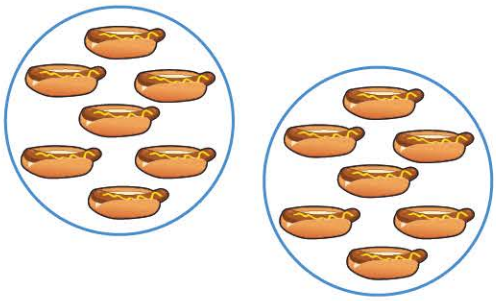

___ + ___ =

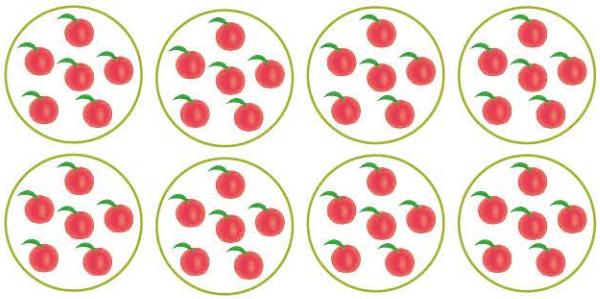

___ + ___ + ___ + ___ + ___ + ___ + ___ + ___ =

http://l-education.com